Welche Zahlen siehst du mit dem Spiegel?

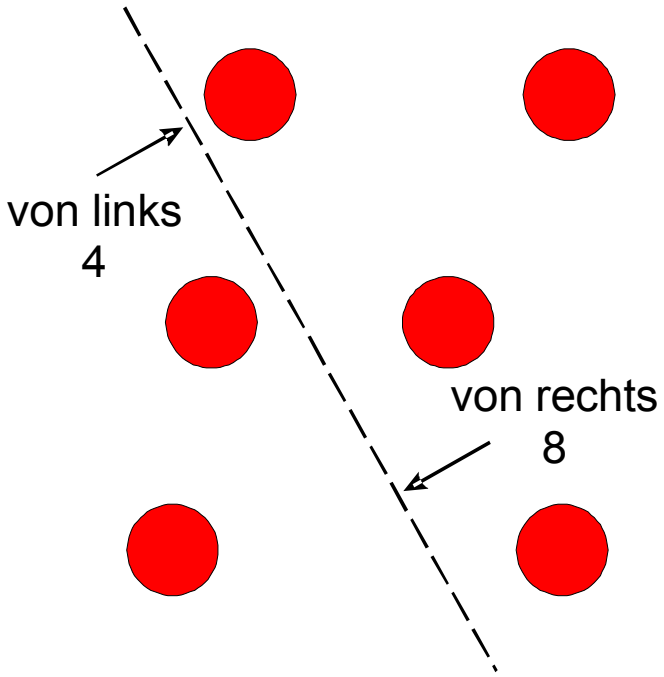

Stelle den Spiegel
auf die Linie.

Von links siehst du 4 Kreise.
Von rechts siehst du 8 Kreise.

Welche Zahlen
kannst du
mit dem Spiegel
sehen?
Probiere!

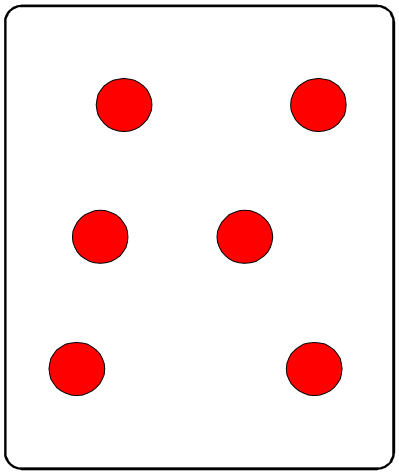

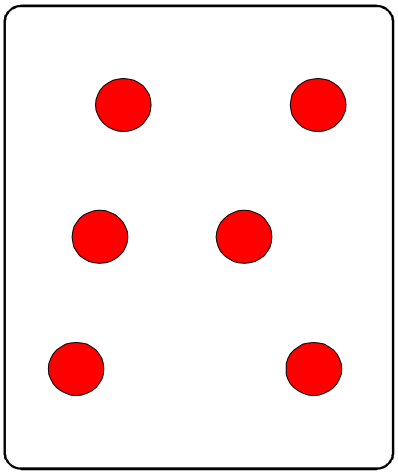

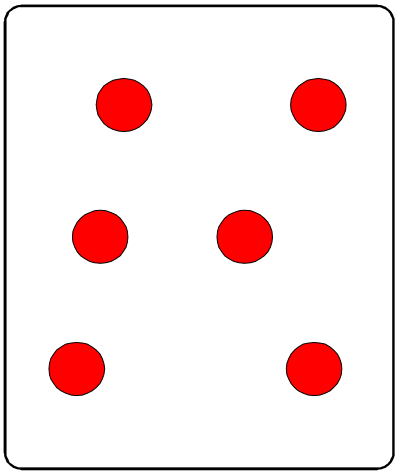

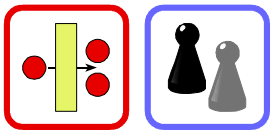

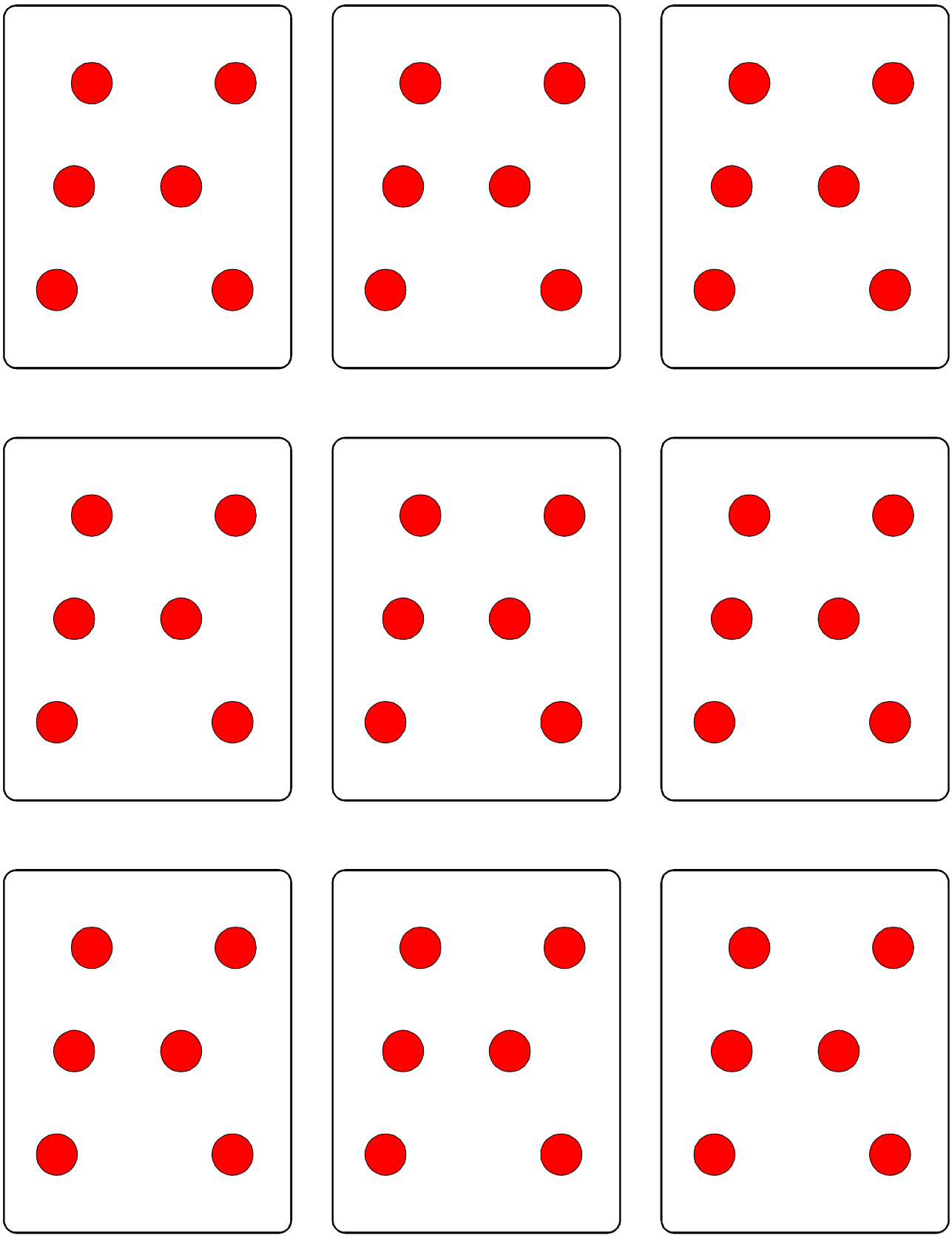

Zeichne für den Spiegel einen Strich.
Schreibe die Zahlen dazu.

Vergleiche mit anderen.