Wie spät ist es in 15 Minuten?

Zeichne die Zeiger in der Uhr ein und notiere die fehlenden Zeiten..

06:45

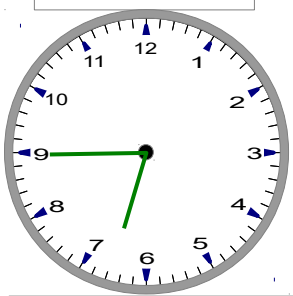

07:00

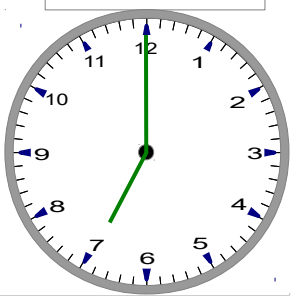

15 Min später

09:50

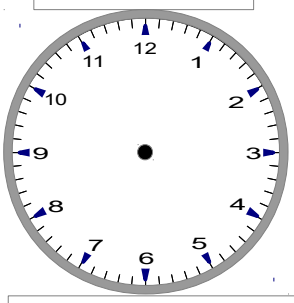

:

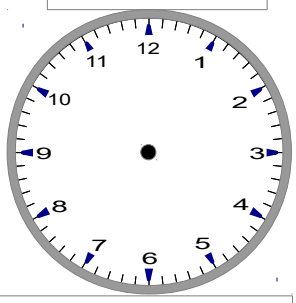

15 Min später

06:45

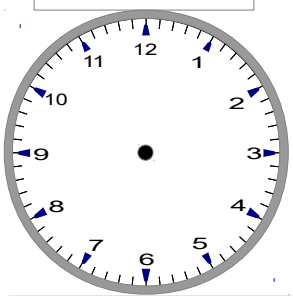

:

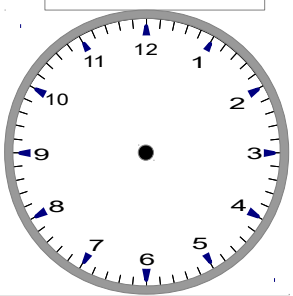

1 h 15 Min später

06:50

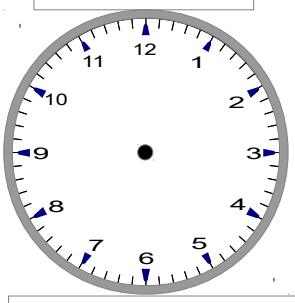

:

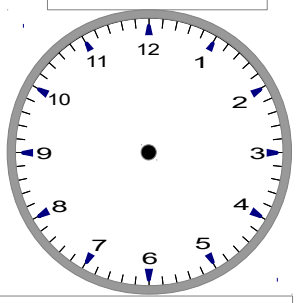

2 h 15 Min später

:

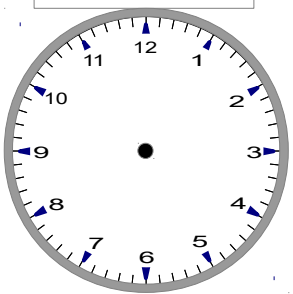

14:30

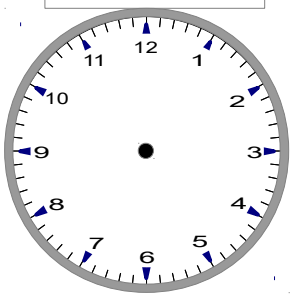

20 Min früher

:

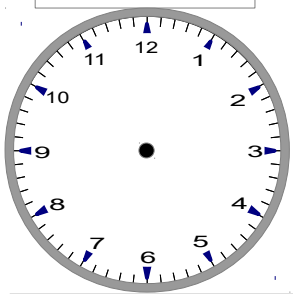

14:30

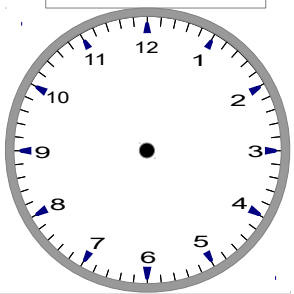

4 h 20 Min früher

Wie spät ist es in 15 Minuten?

Lösungen

Zeichne die Zeiger in der Uhr ein und notiere die fehlenden Zeiten..

06:45

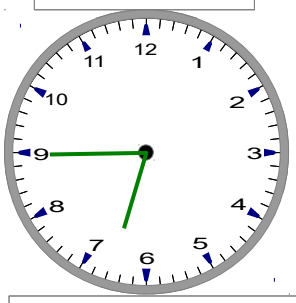

07:00

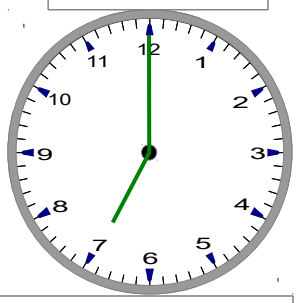

15 Min später

09:50

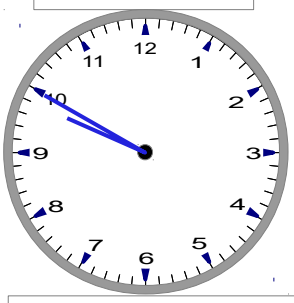

10:05

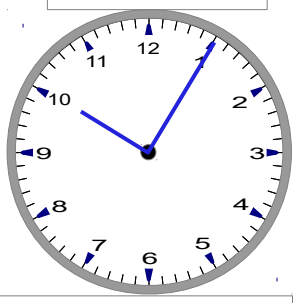

15 Min später

06:45

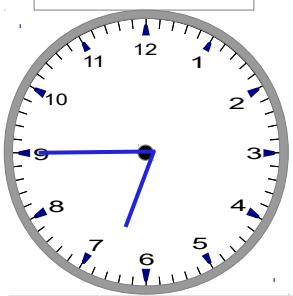

08:00

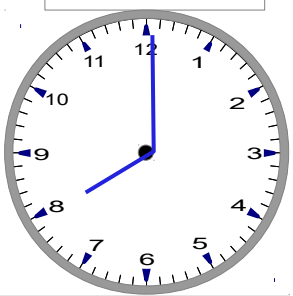

1 h 15 Min später

06:50

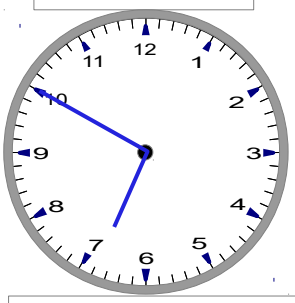

09:05

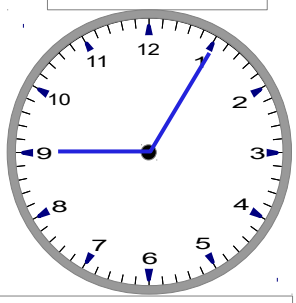

2 h 15 Min später

14:10

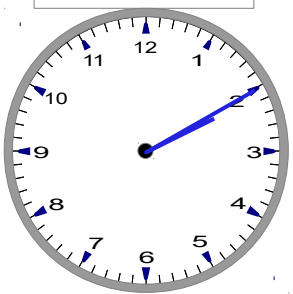

14:30

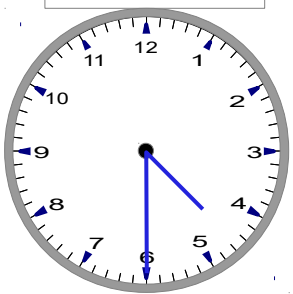

20 Min früher

10:10

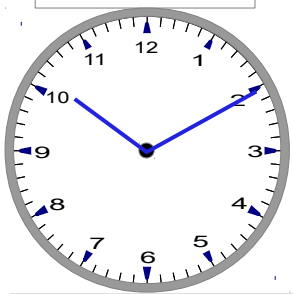

14:30

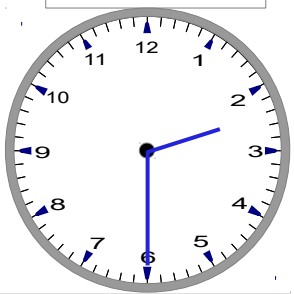

4 h 20 Min früher