Zeichne die abgebildeten Figuren mit den geometrischen Werkzeugen möglichst exakt auf ein leeres weißes Blatt.
Wie heißen die Figuren? Schreibe zu den Figuren a bis g ihren Namen.

a

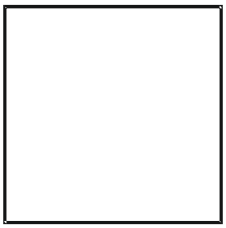

b

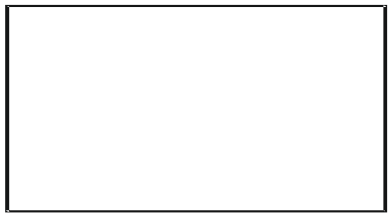

c

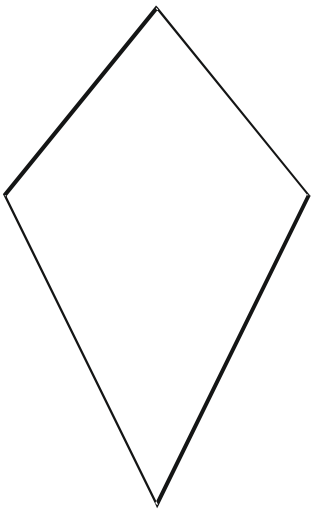

d

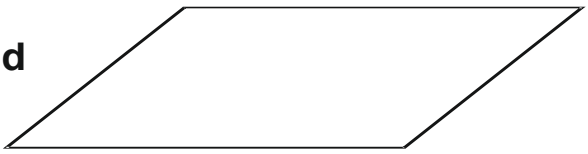

e

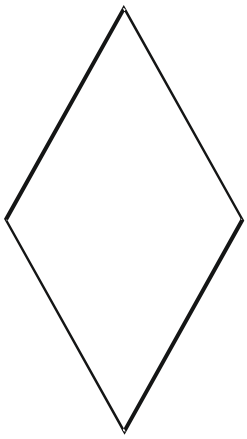

f

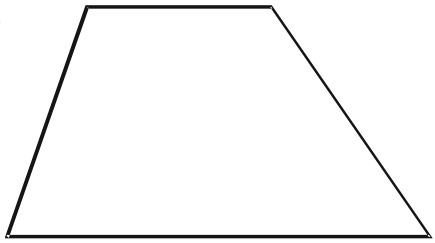

g

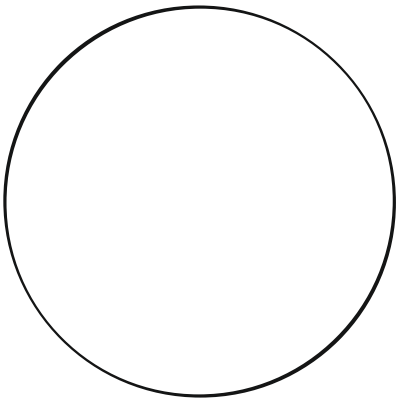

h

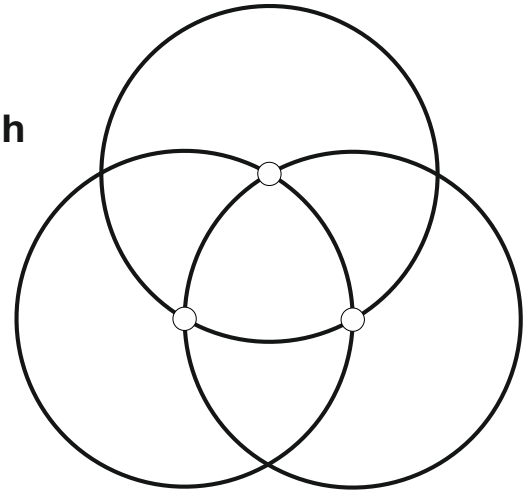